Les balances

1/ Indique combien pèse ces fruits et légumes:

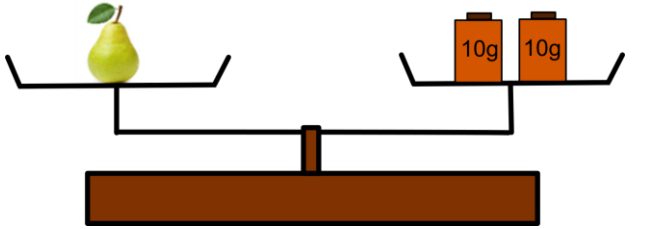	. . . g
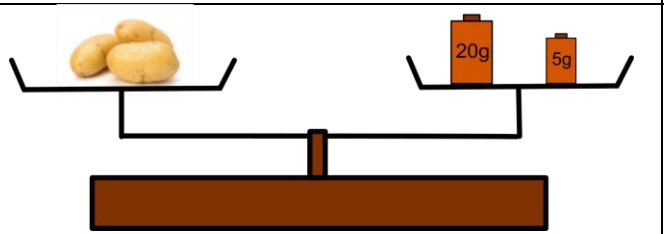	. . . g
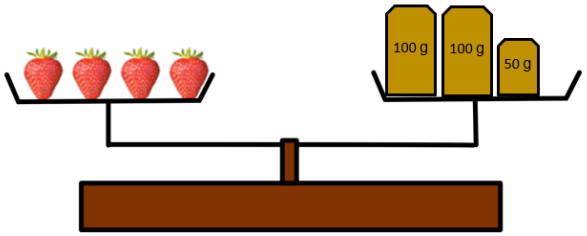	. . . g

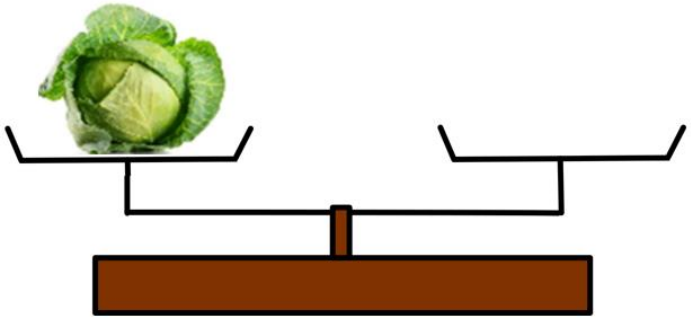

2/ Le chou pèse 410g. Dessine les poids sur la balance :

Les balances

1/ Indique combien pèse ces fruits et légumes:

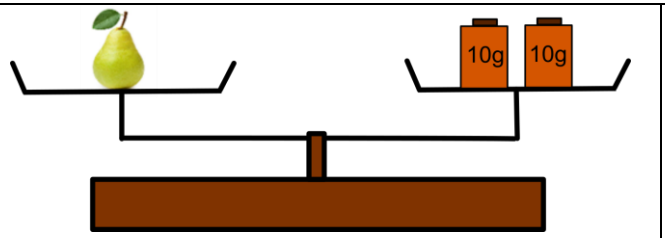	. . . g
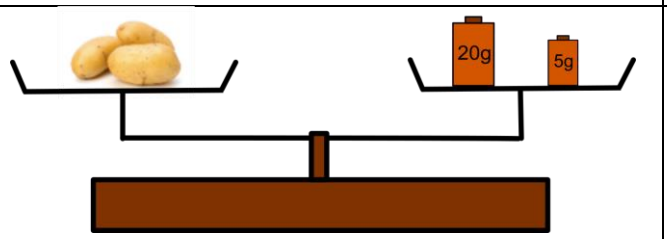	. . . g
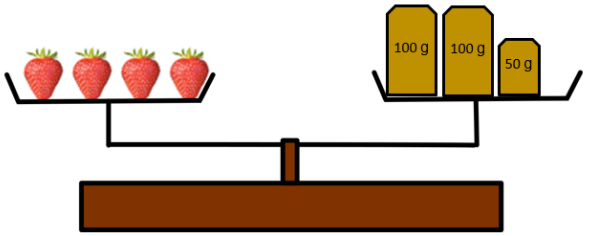	. . . g

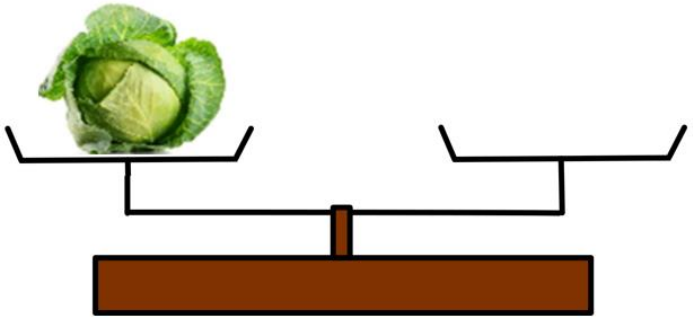

2/ Le chou pèse 410g. Dessine les poids sur la balance :